INDIAN SCHOOL AL WADI AL KABIR

DEPARTMENT OF MATHEMATICS (2023 – 2024)

TOPIC: NUMBER CONCEPTS **RECALL WORKSHEET**

RESOURCE PERSON: Ms. Mariyam L

NAME: _____ CLASS: II SEC: _____ DATE: _____

Q1. Write the number names for the given numbers. Do not forget to begin the number name with a capital letter.

a. 56

b. 48

c. 100

Q2. Write the numbers that come before and after the given numbers.

a. ___ 29 ___

b. ___ 66 ___

c. ___ 85 ___

Q3. Arrange the numbers in ascending order.

57 60 97 29

_____ _____ _____ _____

90 18 78 65

_____ _____ _____ _____

Q4.

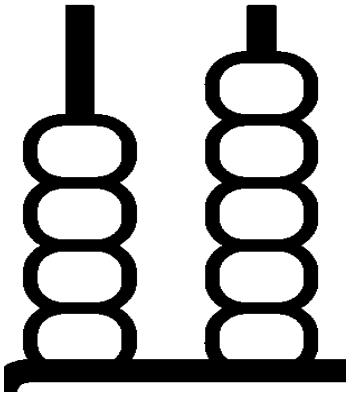

Identify the number shown on the abacus and expand it in two ways.

Number - _____

____ = _____ Tens + ____ Ones

= _____ + _____

Q5.

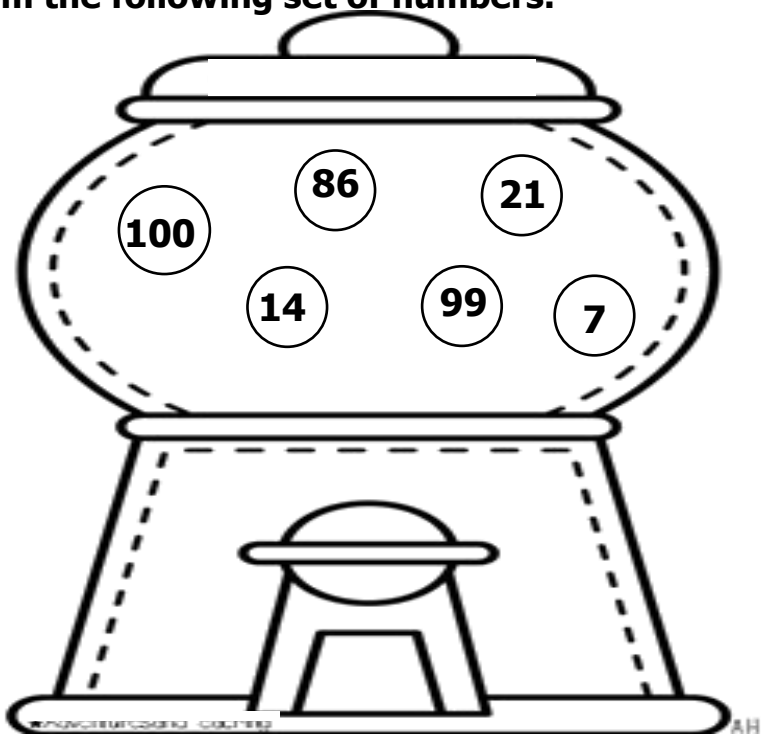

Tick the ball with the smallest number and colour the ball with the biggest number from the following set of numbers.

Q6. Arrange the numbers in descending order.

53	3	13	63
____	_____	_____	_____

81	20	80	6
____	_____	_____	_____